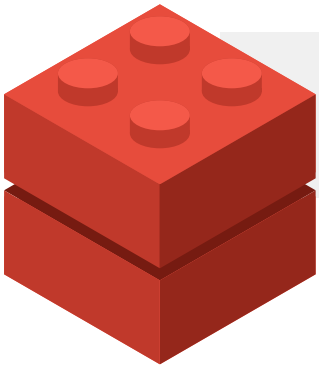

2X2 BRICK GRAPH

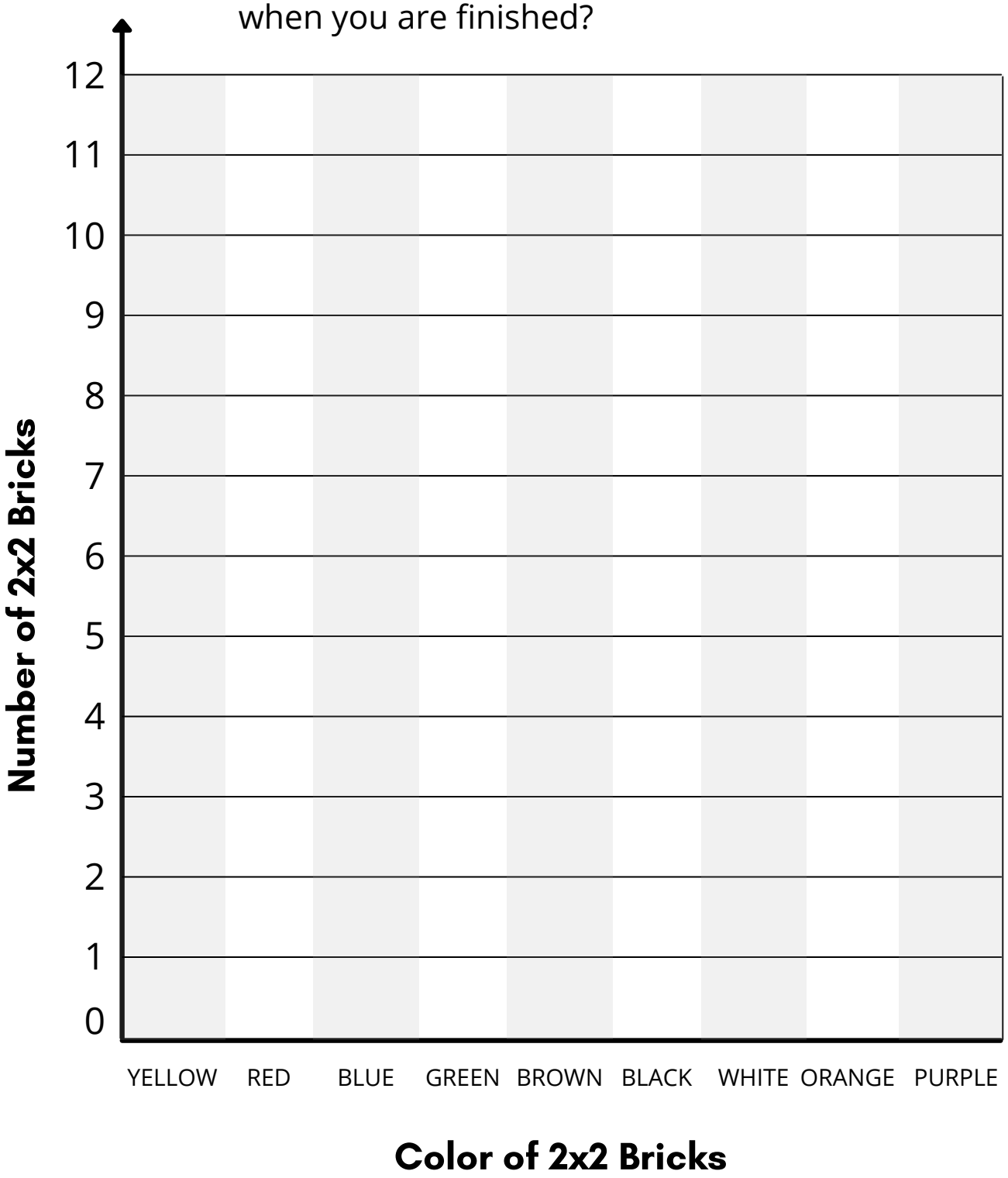

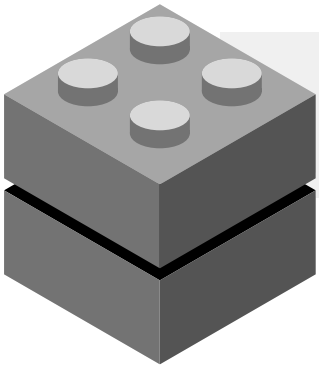

How many bricks are in the bin? How many of each color is in the bin? Count, color, and graph to find the answer! What can you build with the bricks when you are finished?

2X2 BRICK GRAPH

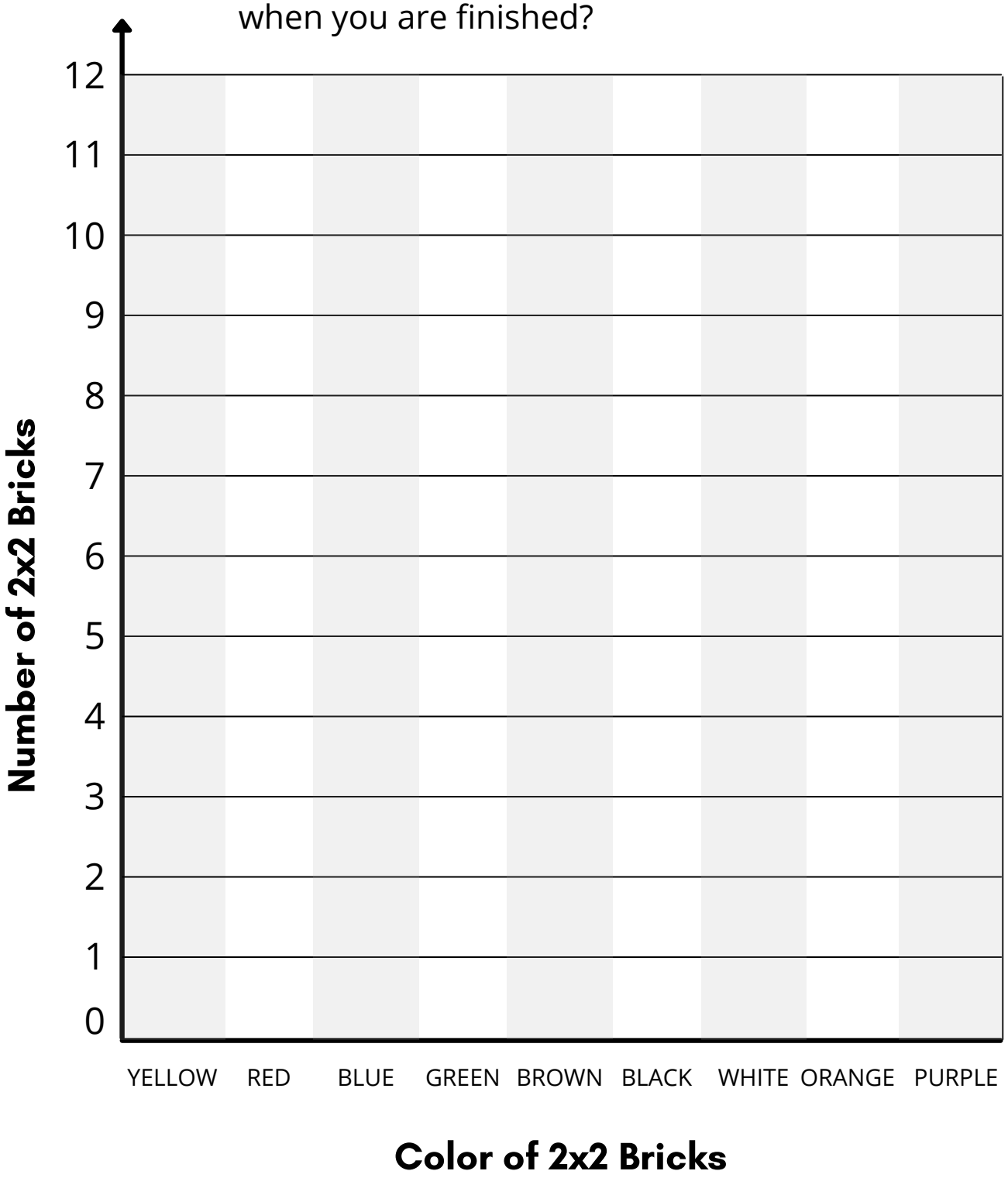

How many bricks are in the bin? How many of each color is in the bin? Count, color, and graph to find the answer! What can you build with the bricks when you are finished?